Horizontal and Vertical Lines

To identify horizontal and vertical lines.

1)

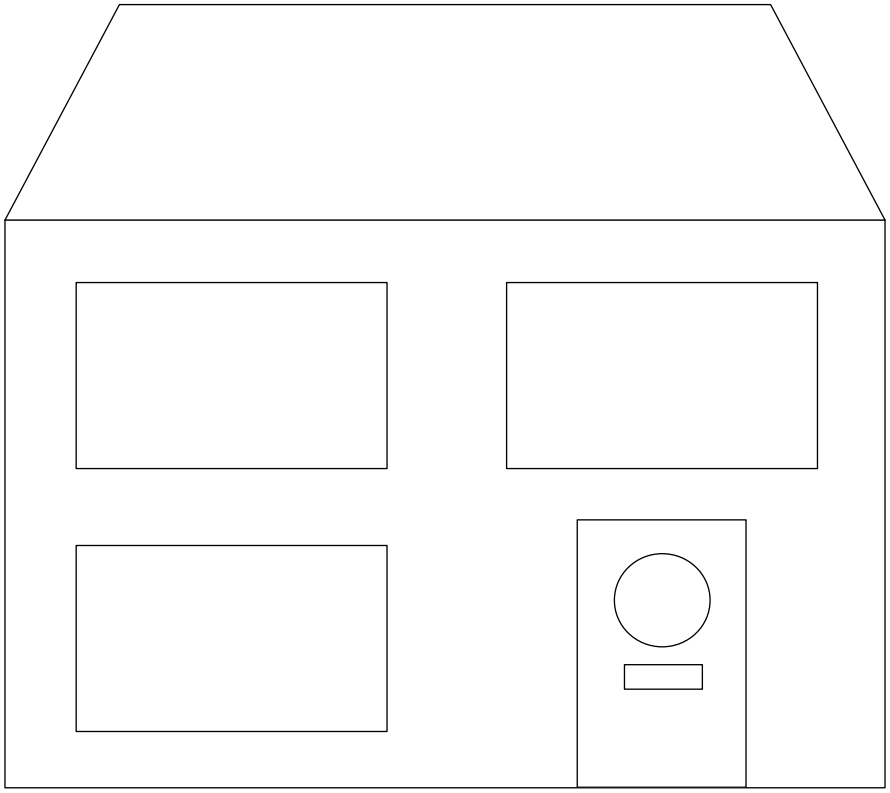

a) Mark the vertical lines in blue.
b) Mark the horizontal lines in red.

2) Draw:
a) 3 vertical lines
b) 3 horizontal lines
c) 3 lines that are neither vertical nor horizontal

a)	b)	c)

Horizontal and Vertical Lines **Answers**

1)

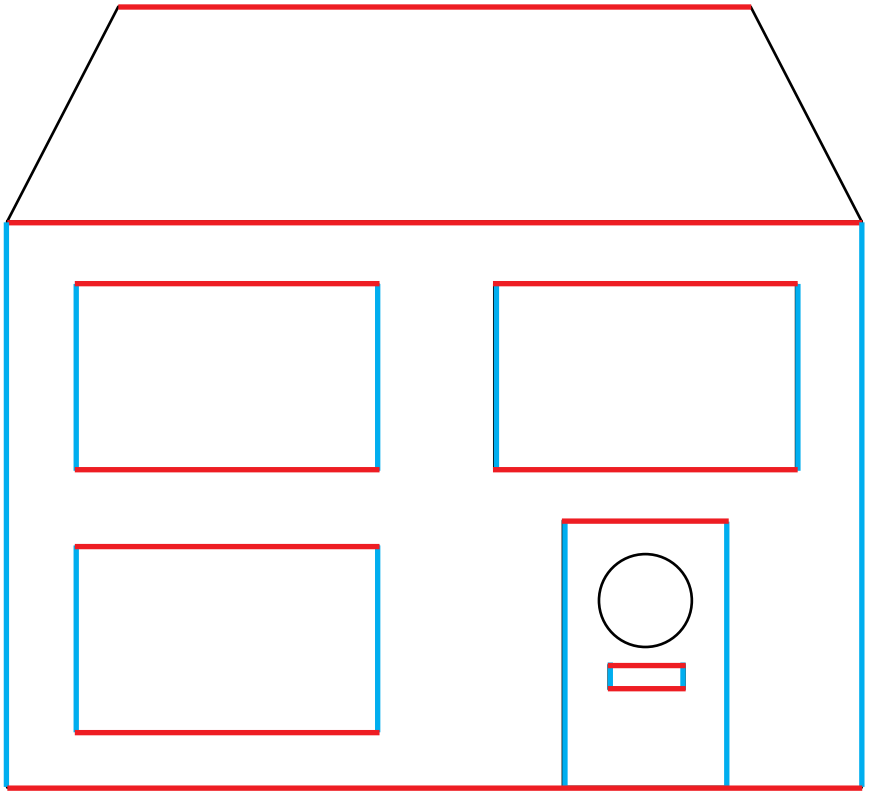

2)

a)	b)	c)
3 vertical lines 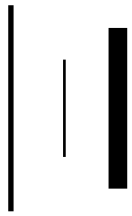	**3 horizontal lines** 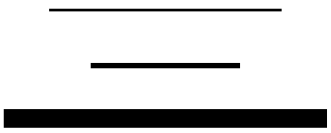	**3 lines neither vertical or horizontal** 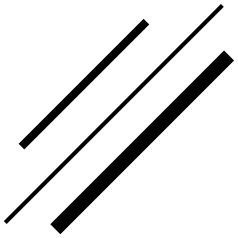

Horizontal and Vertical Lines

To identify horizontal and vertical lines.

1)

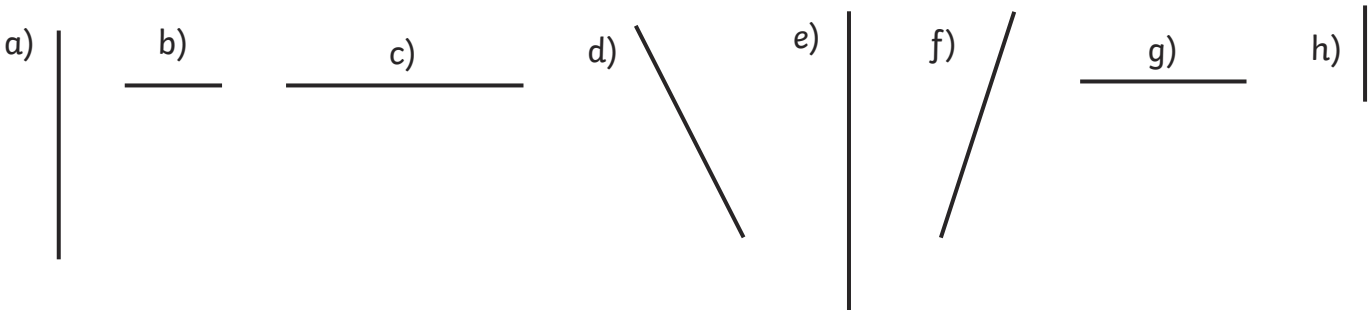

Sort the lines into the correct box in the table. the first one has been done.

Horizontal	Vertical	Neither
	a	

2)

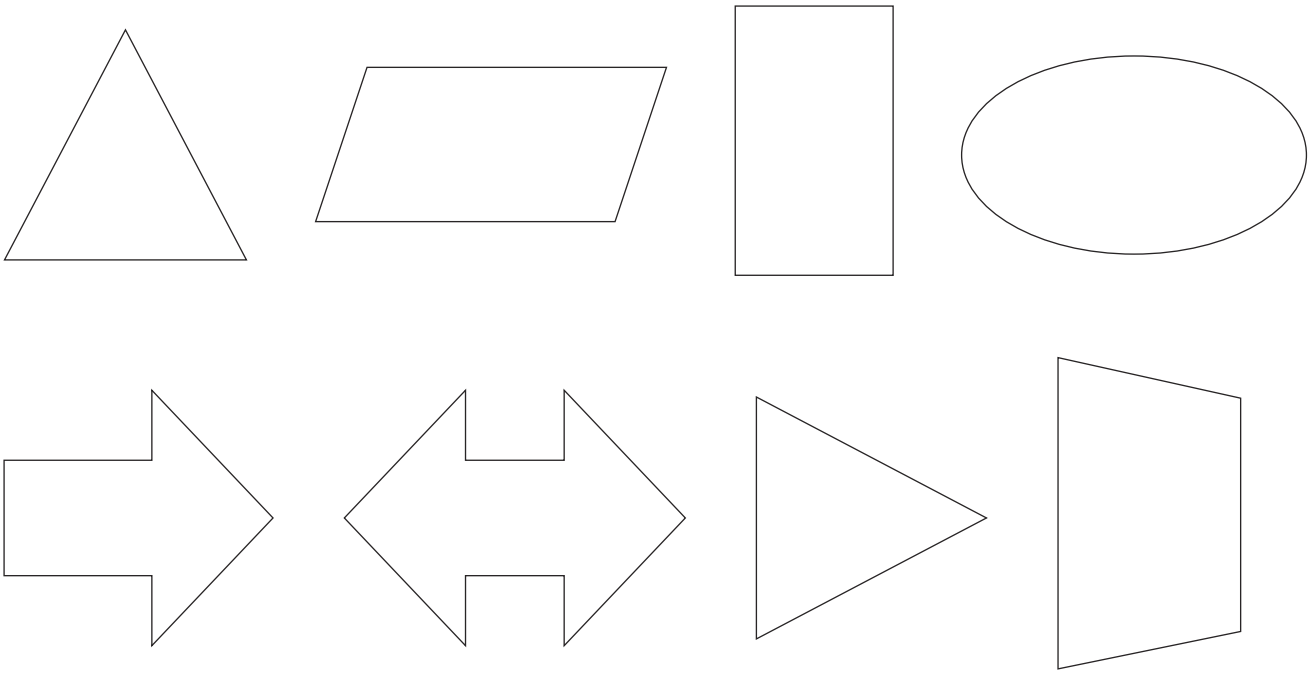

Mark the vertical lines in blue and horizontal lines in red.
Some shapes may have both, or none!

Horizontal and Vertical Lines **Answers**

1)

a)	b)	c)
b c g	**a e h**	**d f**

2)

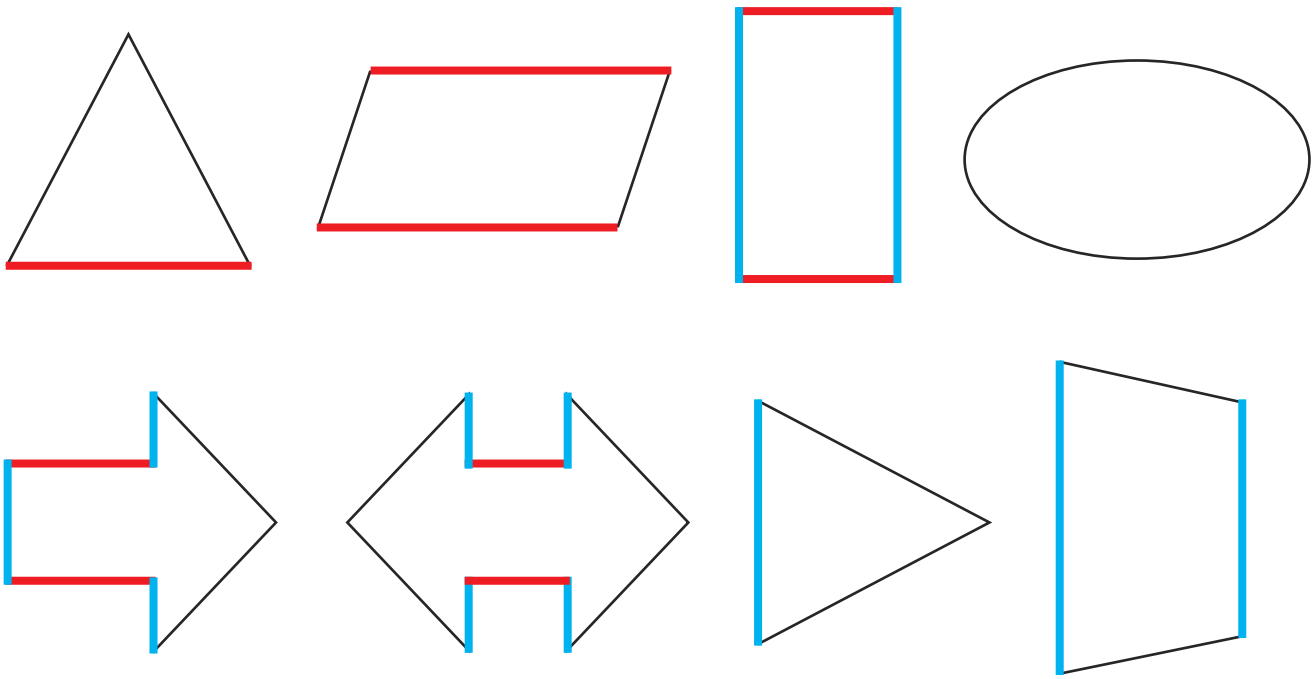

Horizontal and Vertical Lines

To identify horizontal and vertical lines.

1)

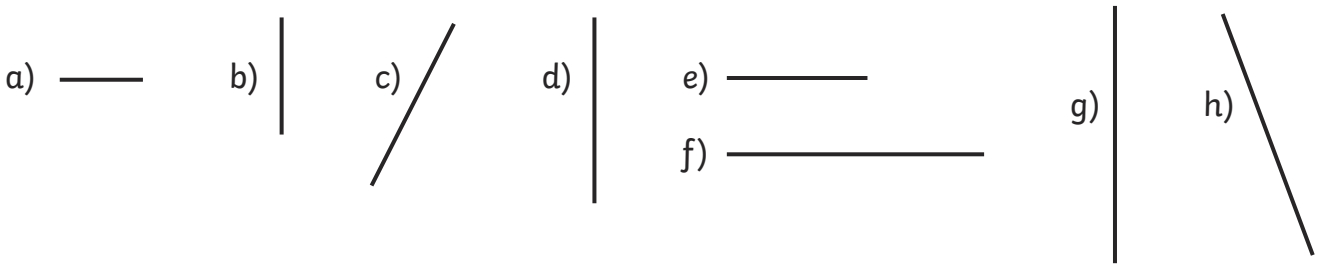

The lines have been sorted into the table, but there are some mistakes.
Cross out the wrong answers in the table and write the letters in the right boxes.

Horizontal	Vertical	Neither
a d e	b g	c h f

2)

a)

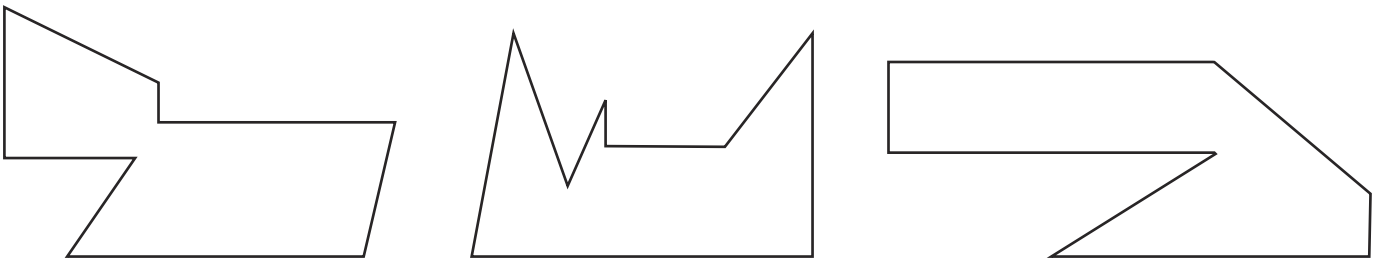

Tick the shapes that have exactly 3 horizontal lines and 2 vertical lines.

b) Draw your own shape that has 3 horizontal lines and 2 vertical lines.

Horizontal and Vertical Lines **Answers**

1)

a)	b)	c)
a ~~d~~ e **f**	b g **d**	c h ~~f~~

2)

a)

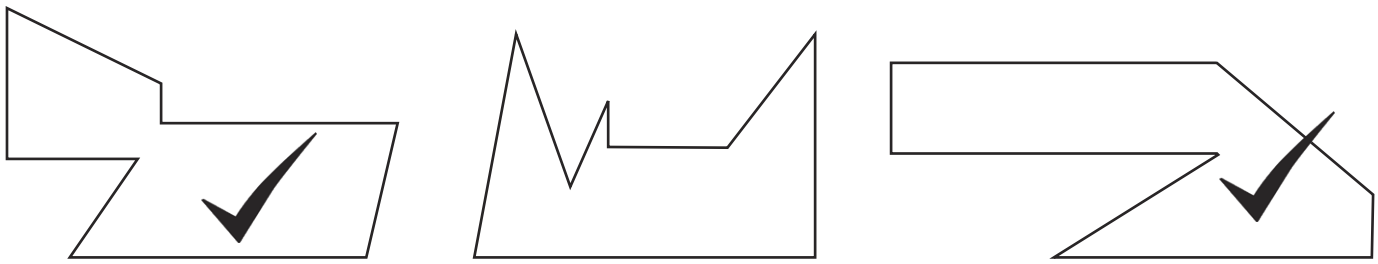

b) Any shapes correctly drawn with 3 horizontal lines and 2 vertical lines.